Name _____ Date _____

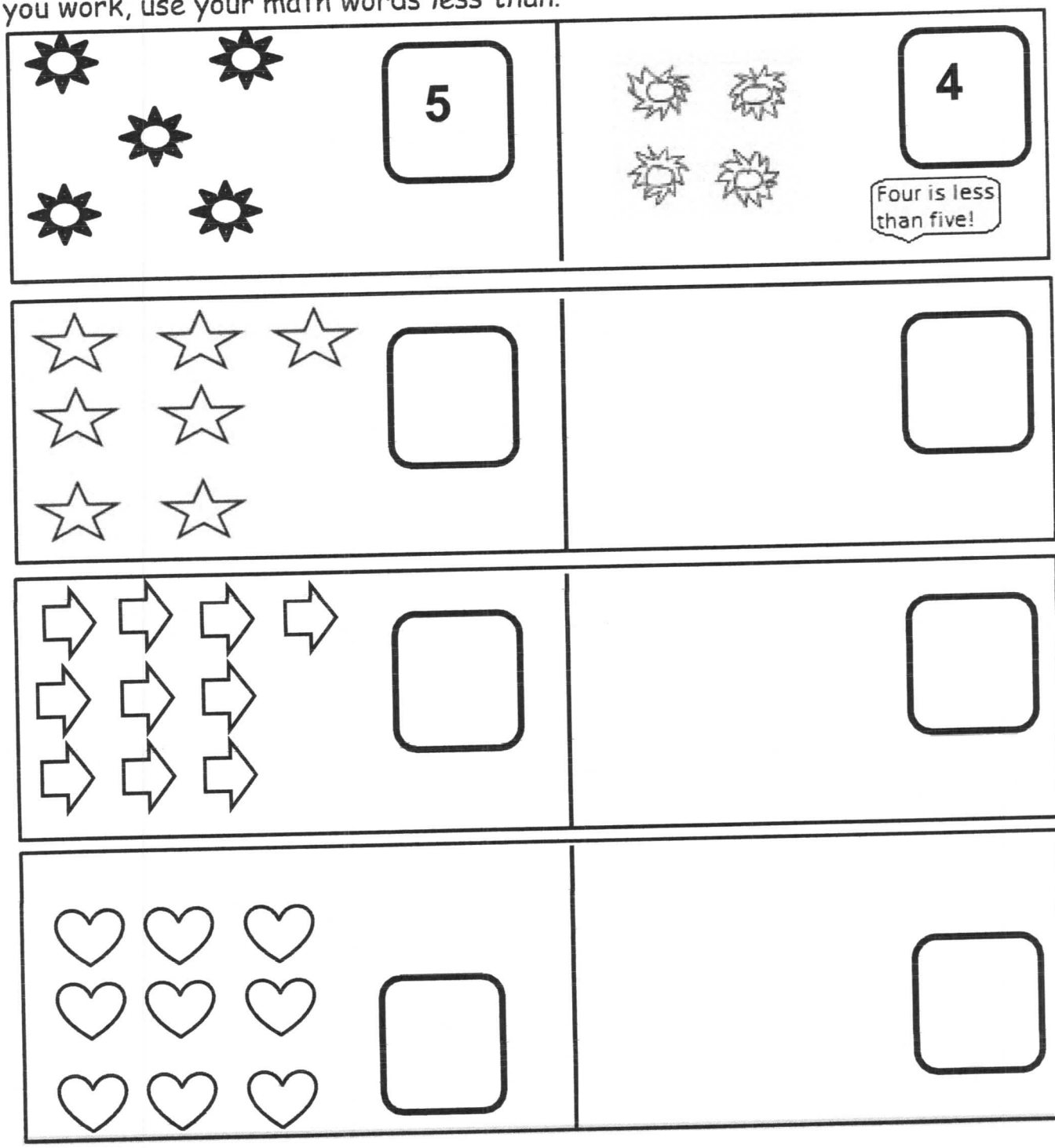

Count the set of objects, and write how many in the box.

Draw a set of circles that has 1 less, and write how many in the box. As you work, use your math words *less than*.

BY-NC-SA This work is licensed under a Creative Commons Attribution-NonCommercial-ShareAlike 3.0 Unported License